Prénom : _____ Date : _____

	CALCUL	La monnaie	Décomposition	

1.

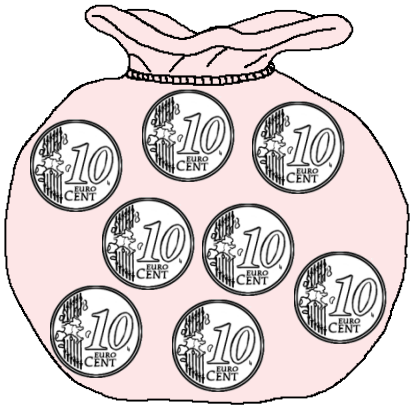

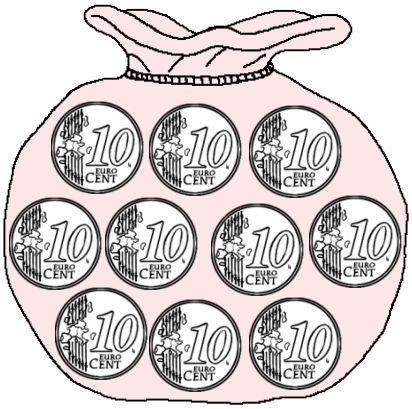

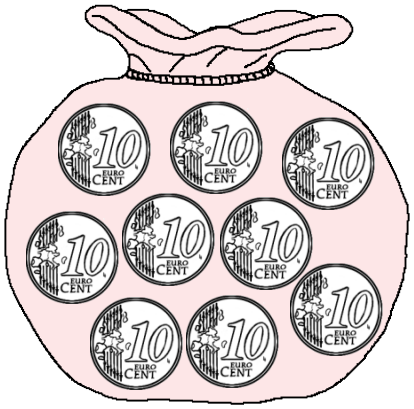

Ecris la somme contenue dans chaque porte-monnaie.

2.

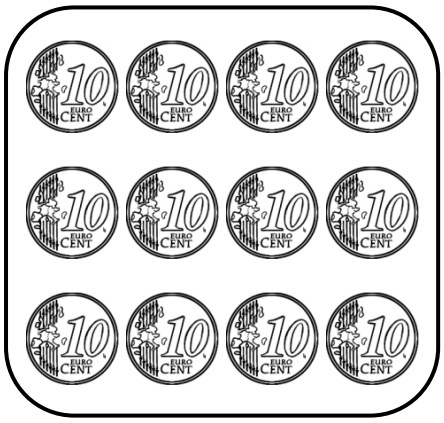

Colorie les pièces pour avoir la somme indiquée.

70

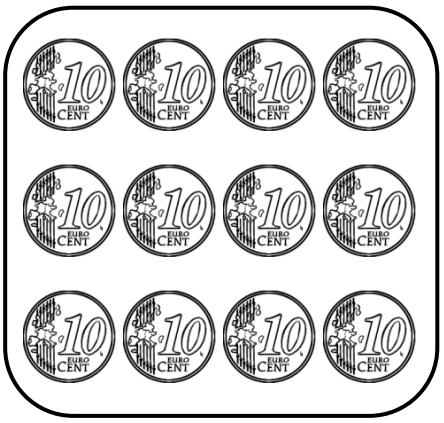

centimes d'€

90

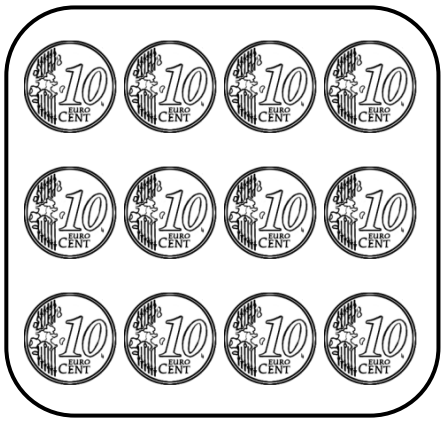

centimes d'€

80

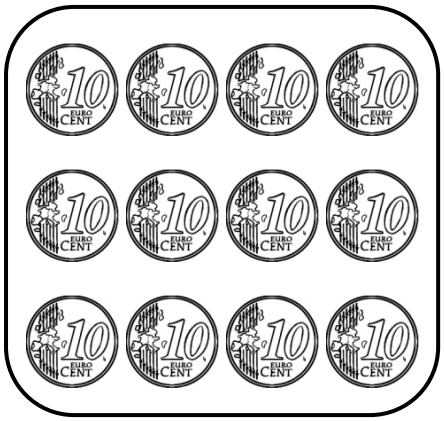

centimes d'€

1 €

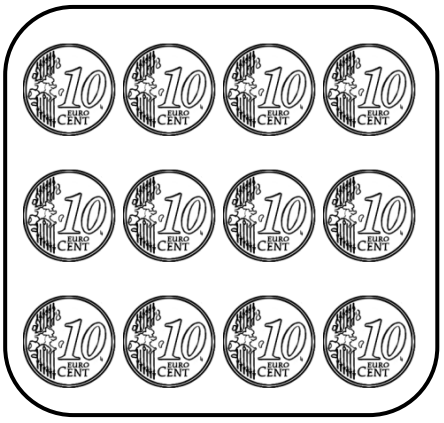

1 € **10**

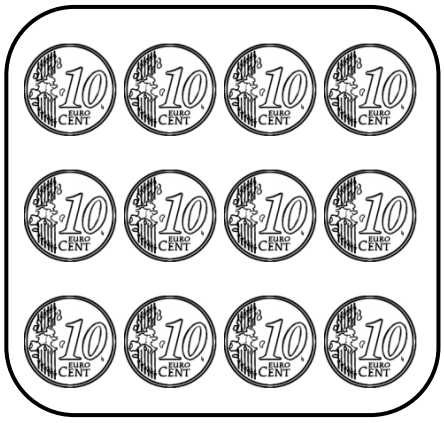

1 € **20**

© Educatifs.net