Prénom : _____ Date : _____

| | | | |
|---|---|---|---|
| CALCUL | La monnaie | Décomposition | |

1.

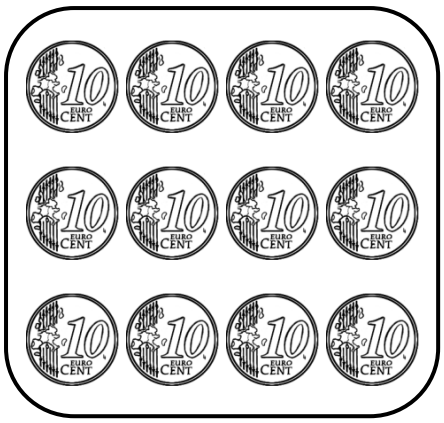

Colorie les pièces pour avoir la somme indiquée.

**40**

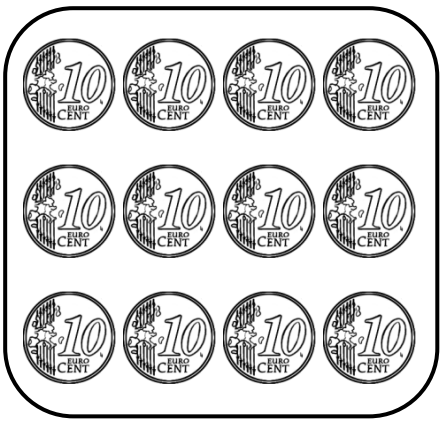

centimes d'€

**60**

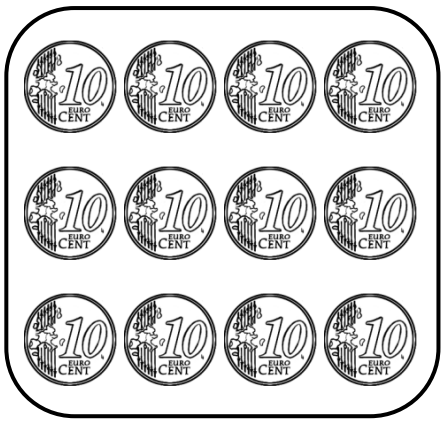

centimes d'€

**20**

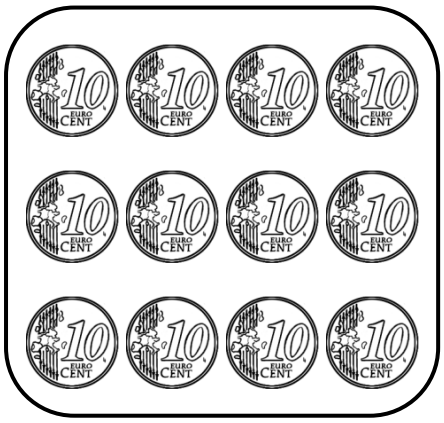

centimes d'€

**50**

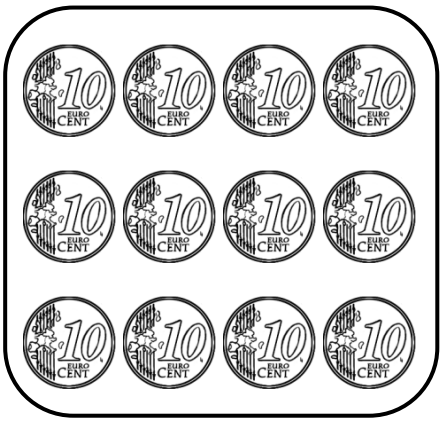

centimes d'€

**30**

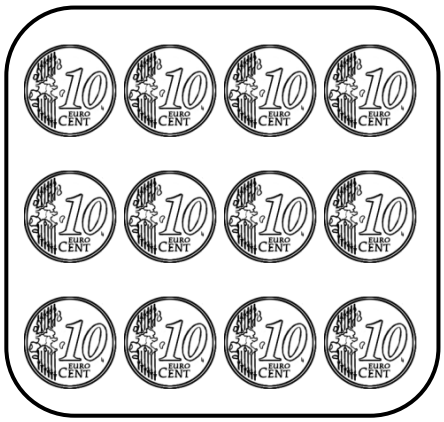

centimes d'€

**70** centimes d'€

2.

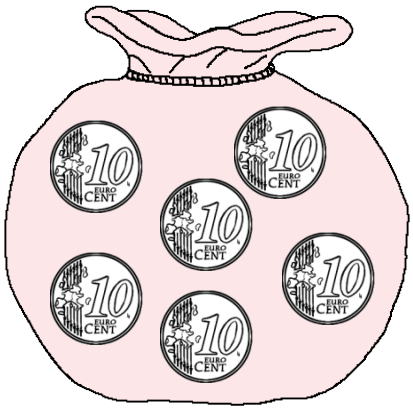

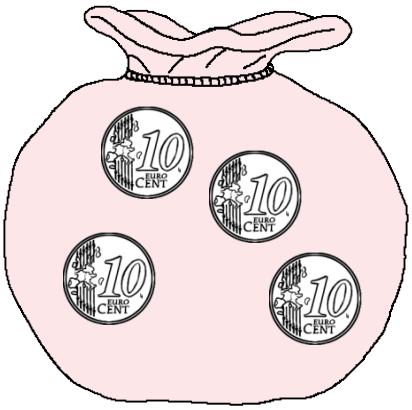

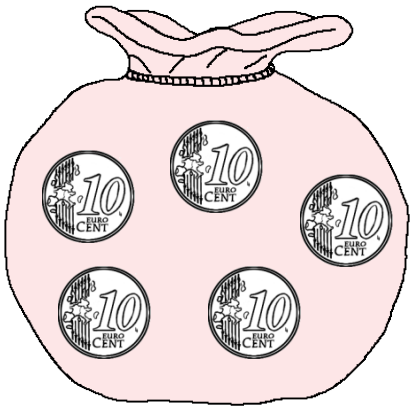

Ecris la somme contenue dans chaque porte-monnaie.

© Educatifs.net