Prénom :

Date

Mathématiques	Les nombres de 0 à 5

1.

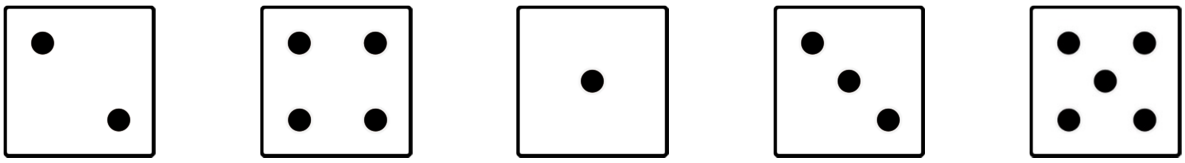

Écrire le nombre indiqué par chaque face du dé.

2.

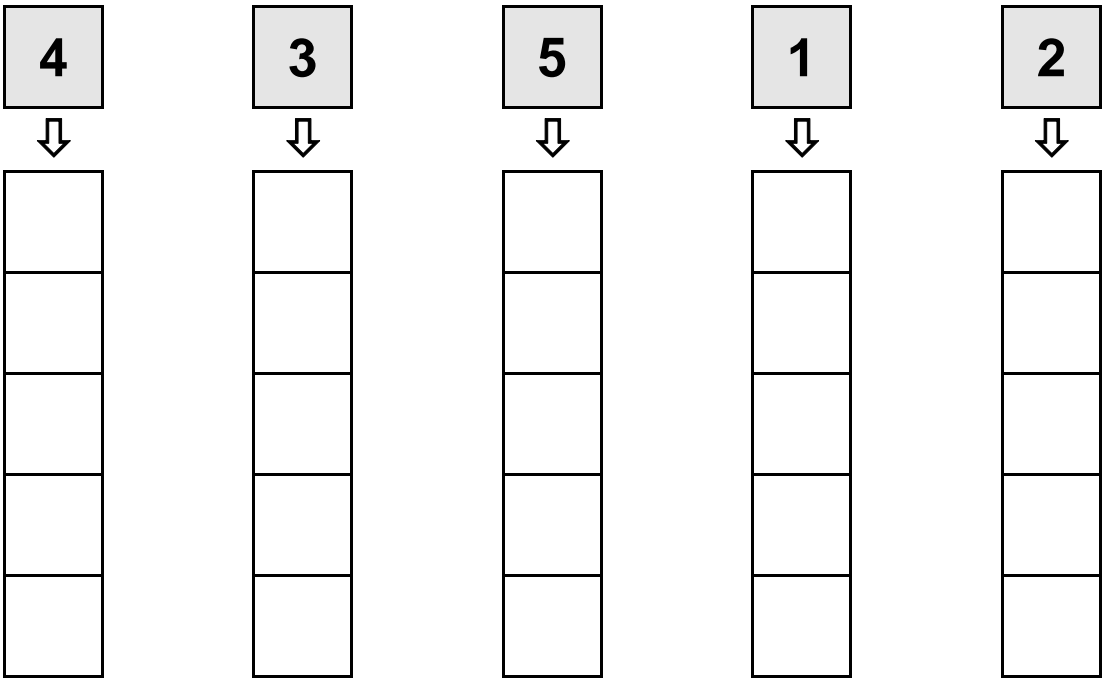

Colorier le nombre de cases.

3.

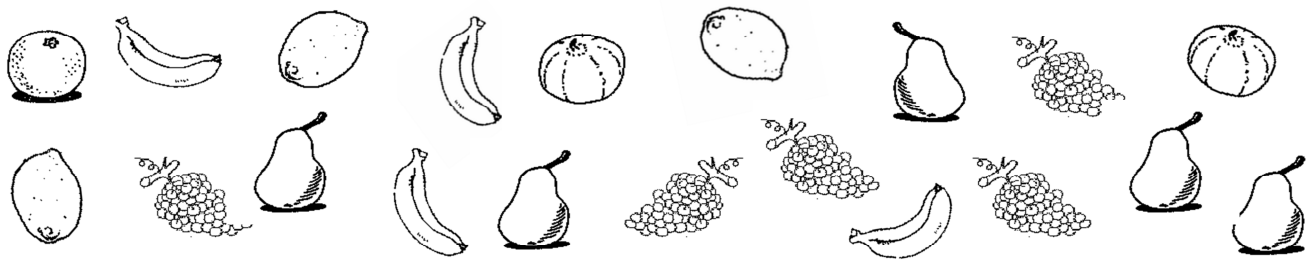

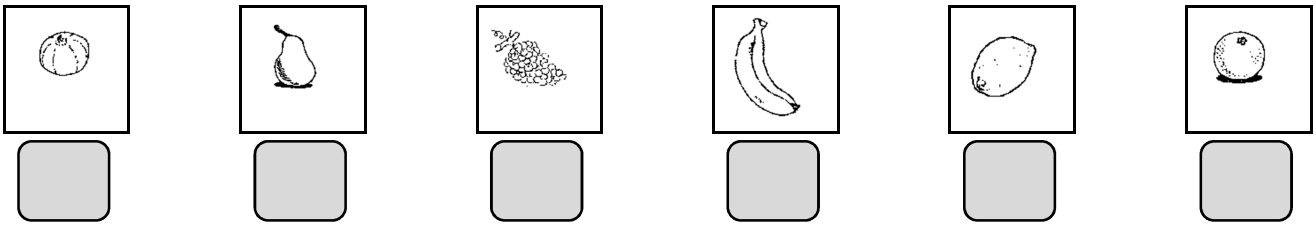

Compter le nombre de fruits.

Reproduction interdite hors du cadre de la classe - Source des cliparts : © Educatifs.net