Prénom : _____ Date : _____

| | Relations et propriétés géométriques | Axe de symétrie | |
|---|---|---|---|

Sur chaque quadrillage, trace le symétrique de la figure grise par rapport l'axe noir.

1.

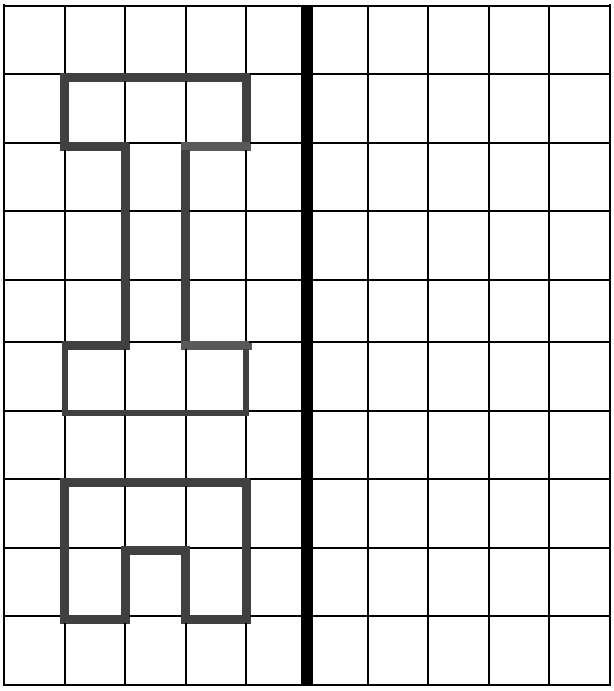

2.

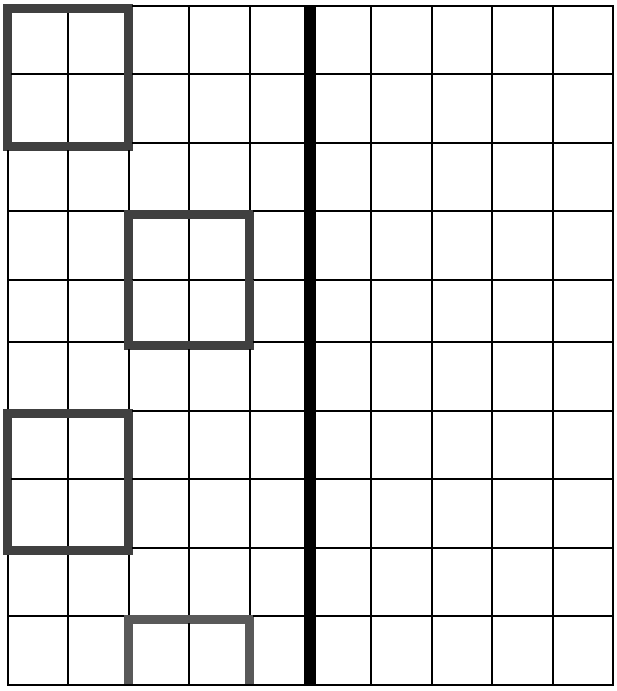

3.

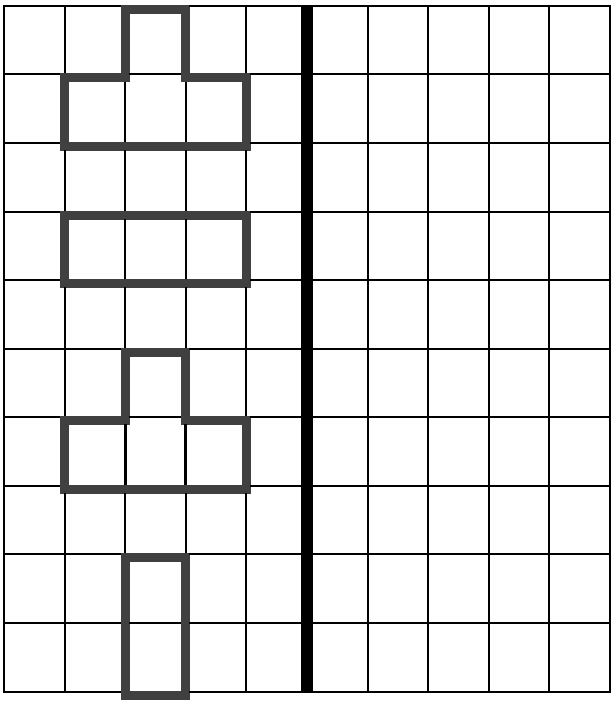

4.

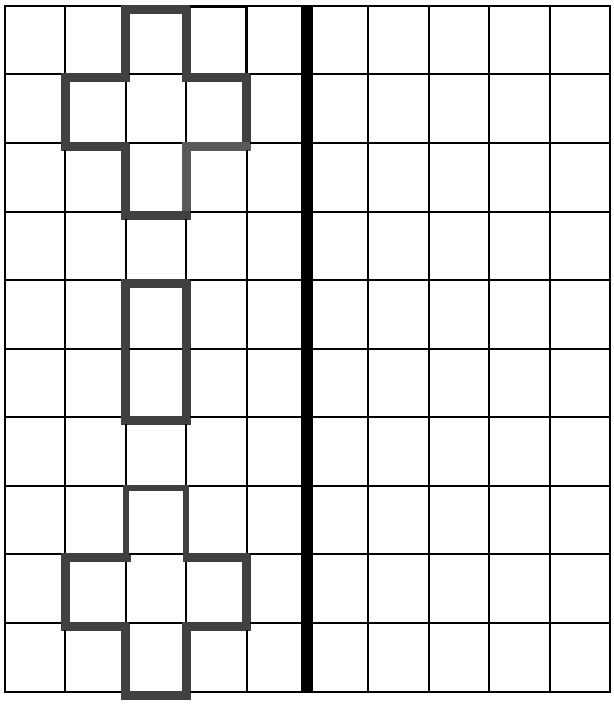

Reproduction interdite hors du cadre de la classe

© Les coccinelles